Complete the following questions. Remember to write out the whole question in your classwork book and to fill in the answer. You may write your answers in colour.

20/04/2020

Unit 9 Capacity

Capacity Practice Worksheet

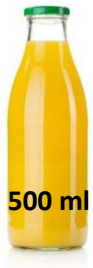

a) What is the capacity of the orange juice bottle? __**500ml**__
b) How many 250 ml glasses will it fill? ____**2**____

c) How many 100ml glasses of water will fill a half litre jug? _____**5**_____

d)

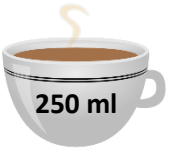

Sue's mother drinks four cups of tea a day.

How many millilitres is this? ____**1 000ml**_____

e) Convert the following:
   I. 2 000ml = _____**2**____ℓ

   II. 3 567ml = ____**3, 567**ℓ___or **3** ℓ**567 ml** _

   III. 2,5 ℓ = ___**2 500**_ ml