My Family

Day 1

Let us look at the number 3

3	three	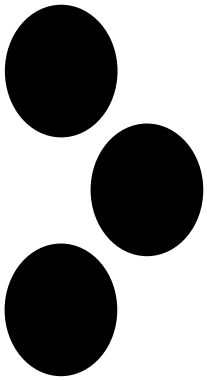	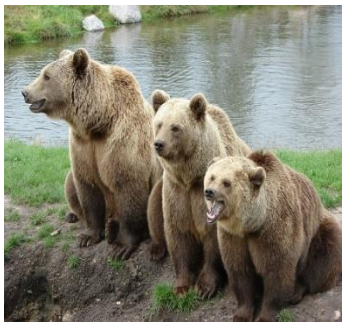

Now look around you and see if you can find things in groups of 3. Here are some examples:

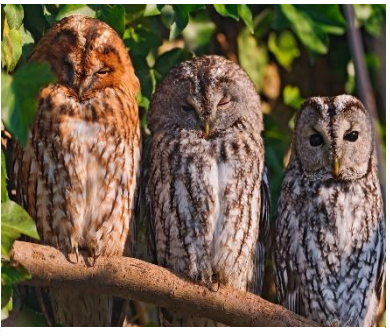

2

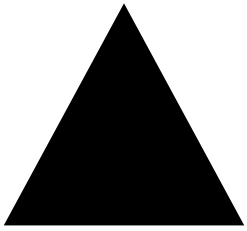

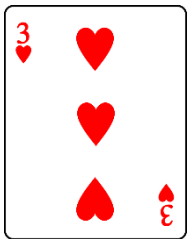

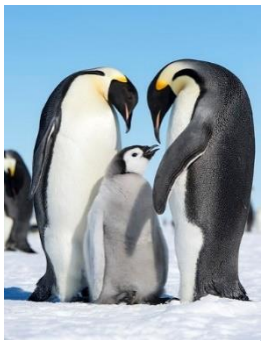

Day 2

Look at the following table. Which groups are equal to each other?

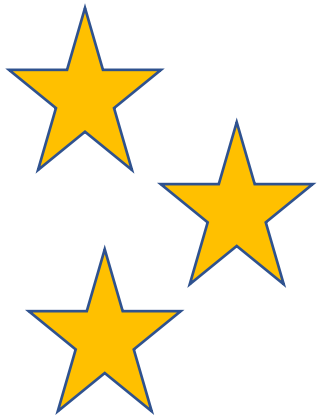	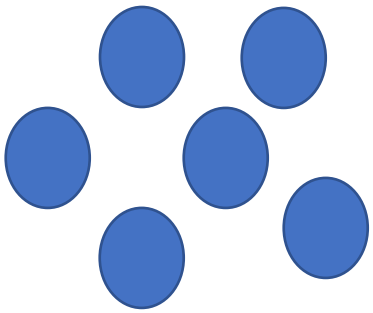	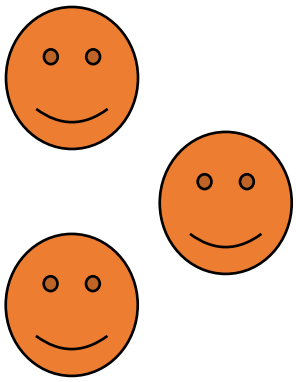
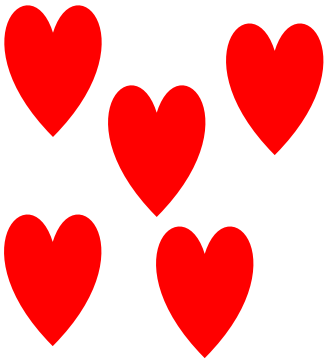	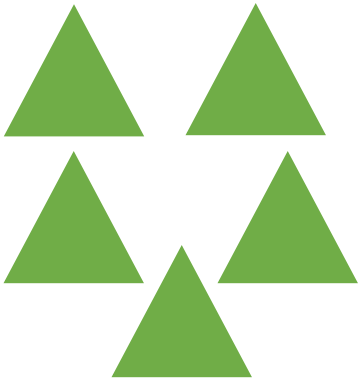	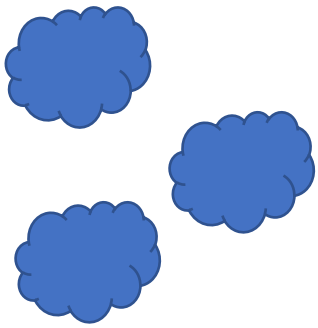
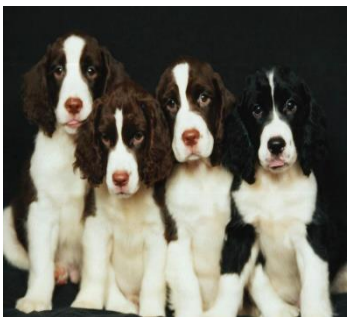	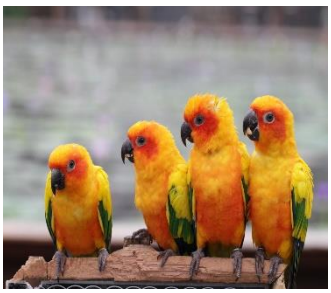	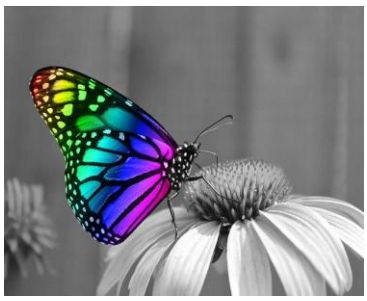

Now find a pile of toys, divide the pile into 2 groups that are equal.

Day 3

Look at the following table. Which group is less than?

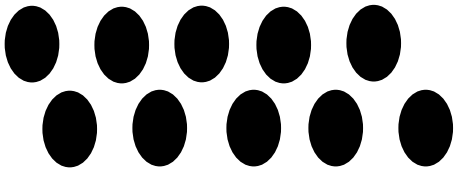	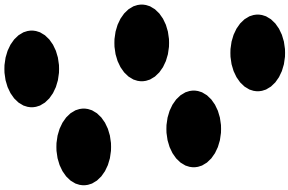
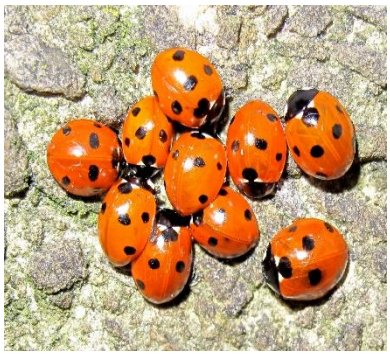	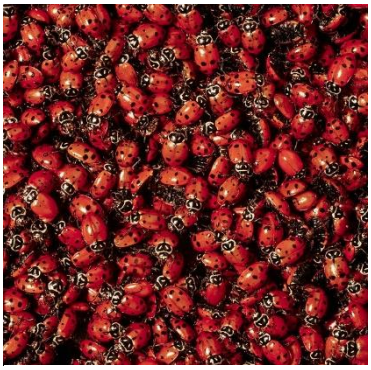
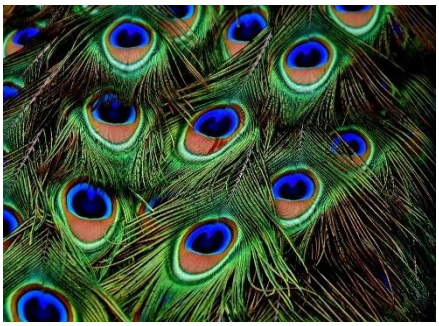	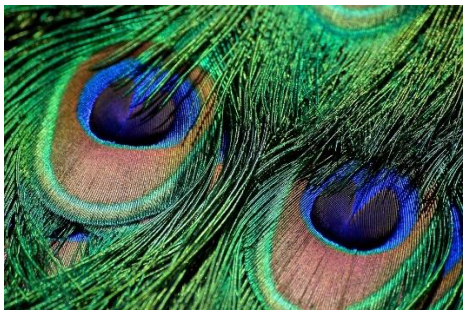

Now take your pile of toys and make 2 piles. Make one pile less than the other.

Day 4

Today we are looking at things that are more than. Which of the following groups show things that are more?

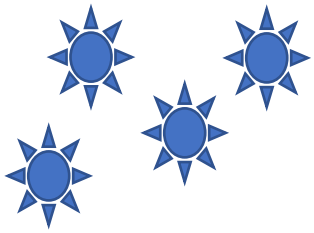	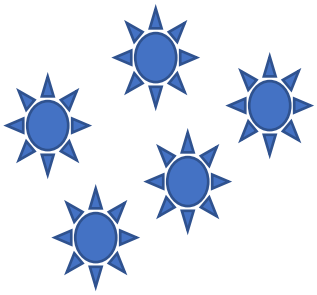	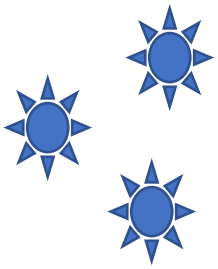
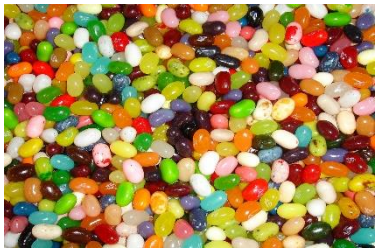	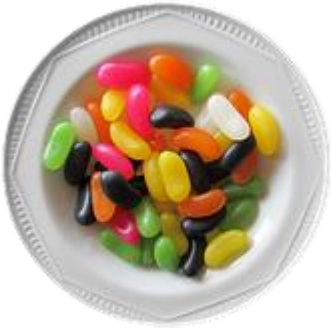	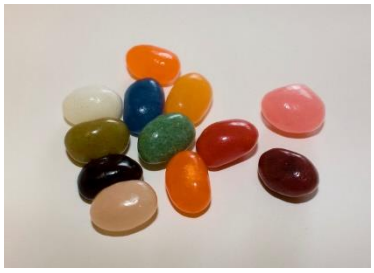
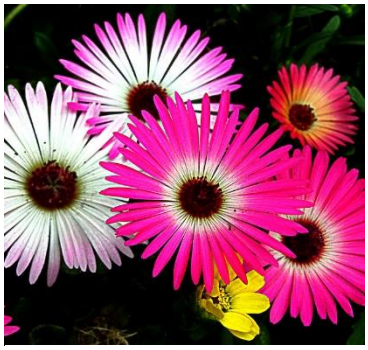	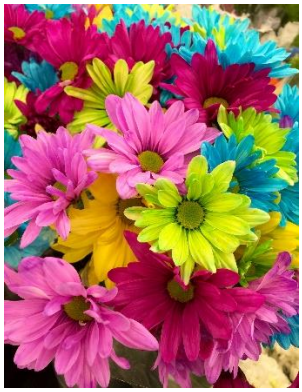	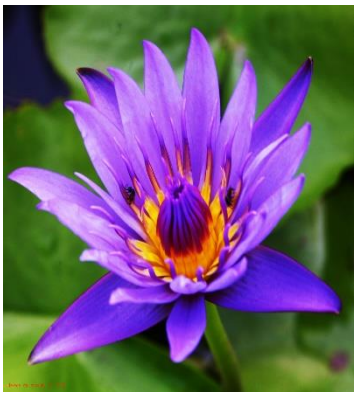

Day 5

1.

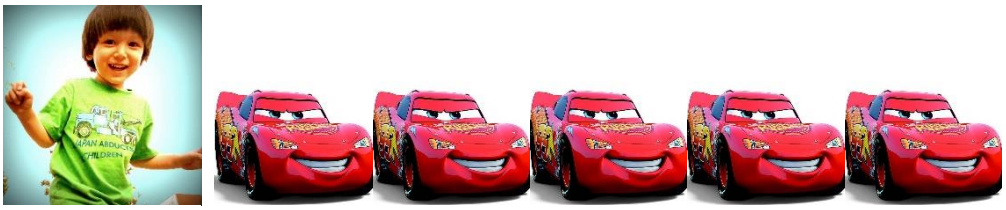

Jeromy has 5 cars. Donald takes 2 away. How many cars does Jeromy have left?

2.

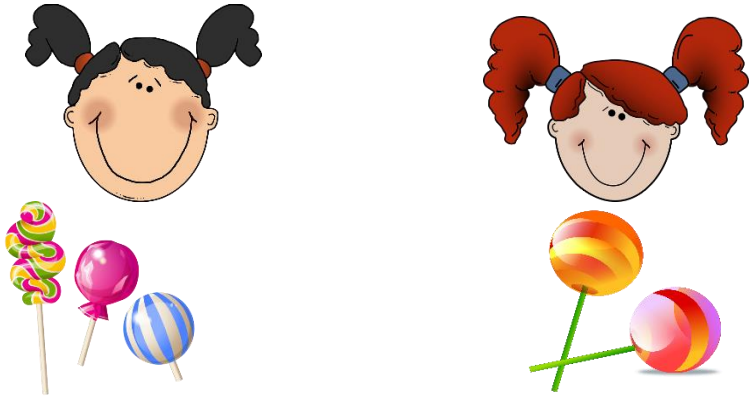

Kiara has 3 lollipops, Samantha has 2 lollipops. How many lollipops have they got together?

3.

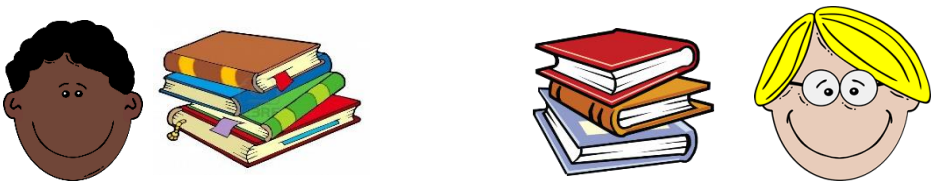

Thato has 4 books and Steven has 3 books. How many books do they have together?